Ms.Rice SET Teacher

Maths Stations Activities

Junior Infants

May 18th – May 22nd 2020

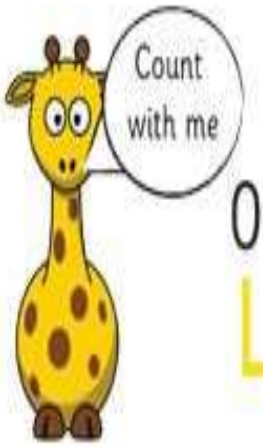

My number line

0 1 2 3 4 5 6 7 8 9 10

Teachers Pet copyright www.tpet.co.uk

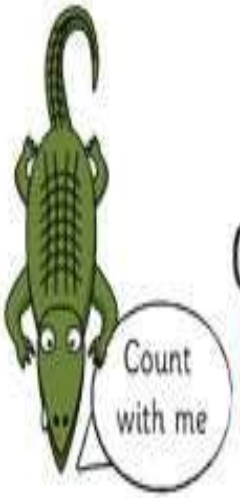

My number line

0 1 2 3 4 5 6 7 8 9 10

Teachers Pet copyright www.tpet.co.uk

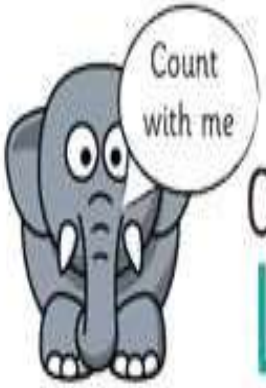

My number line

0 1 2 3 4 5 6 7 8 9 10

Teachers Pet copyright www.tpet.co.uk

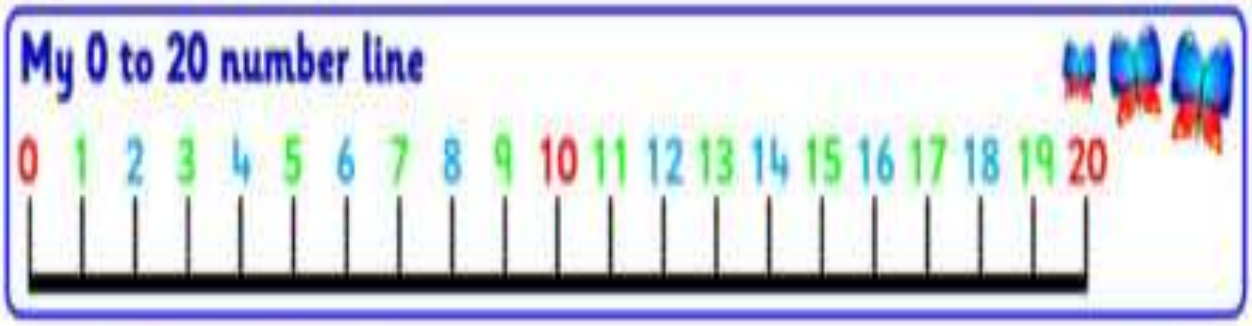

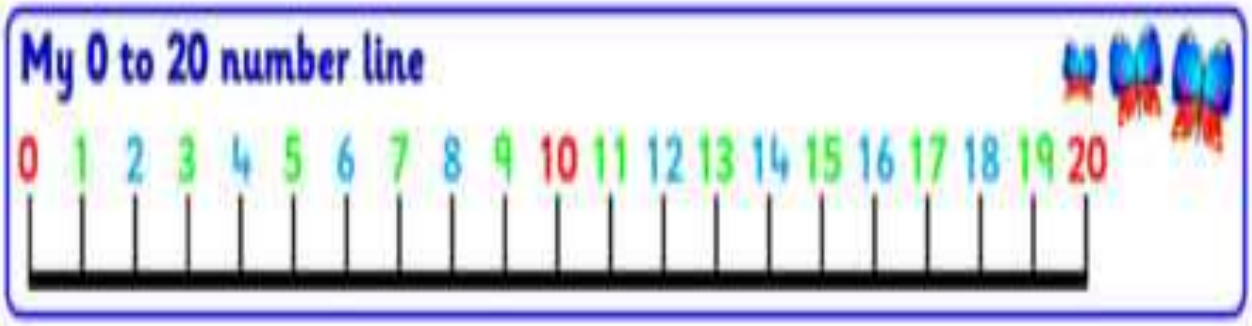

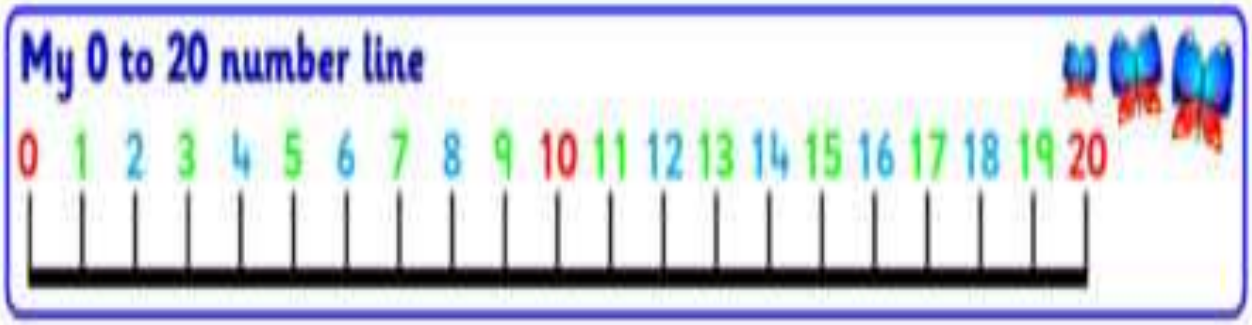

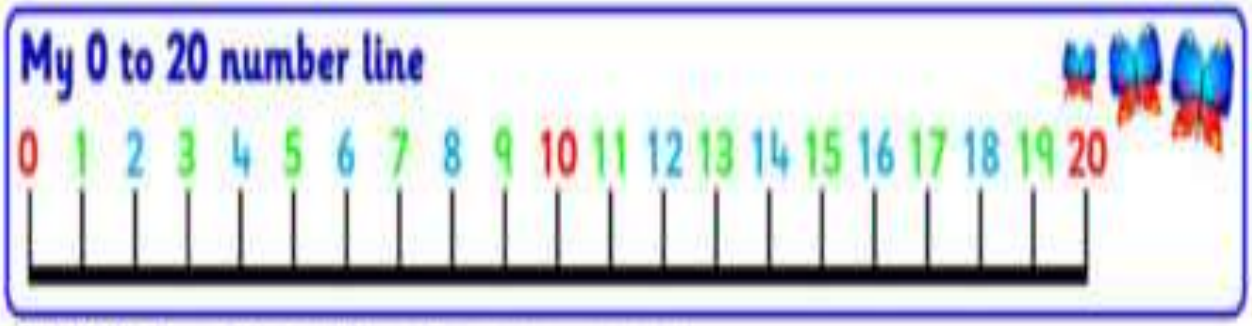

Simple 0-20 numberlines

SparkleBox © Copyright 2009, SparkleBox Teacher Resources (www.sparklebox.co.uk)

Name:

Apple Count On

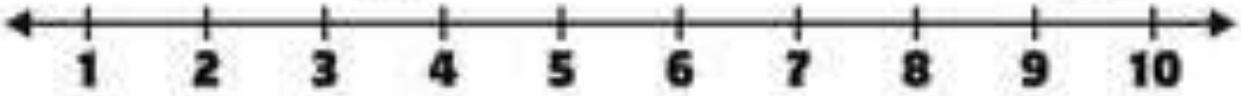

Print the number that comes after.

2 ___	6 ___
9 ___	4 ___
1 ___	8 ___
5 ___	3 ___

Worksheetbee

1,2,3.

WRITE EACH MISSING NUMBER

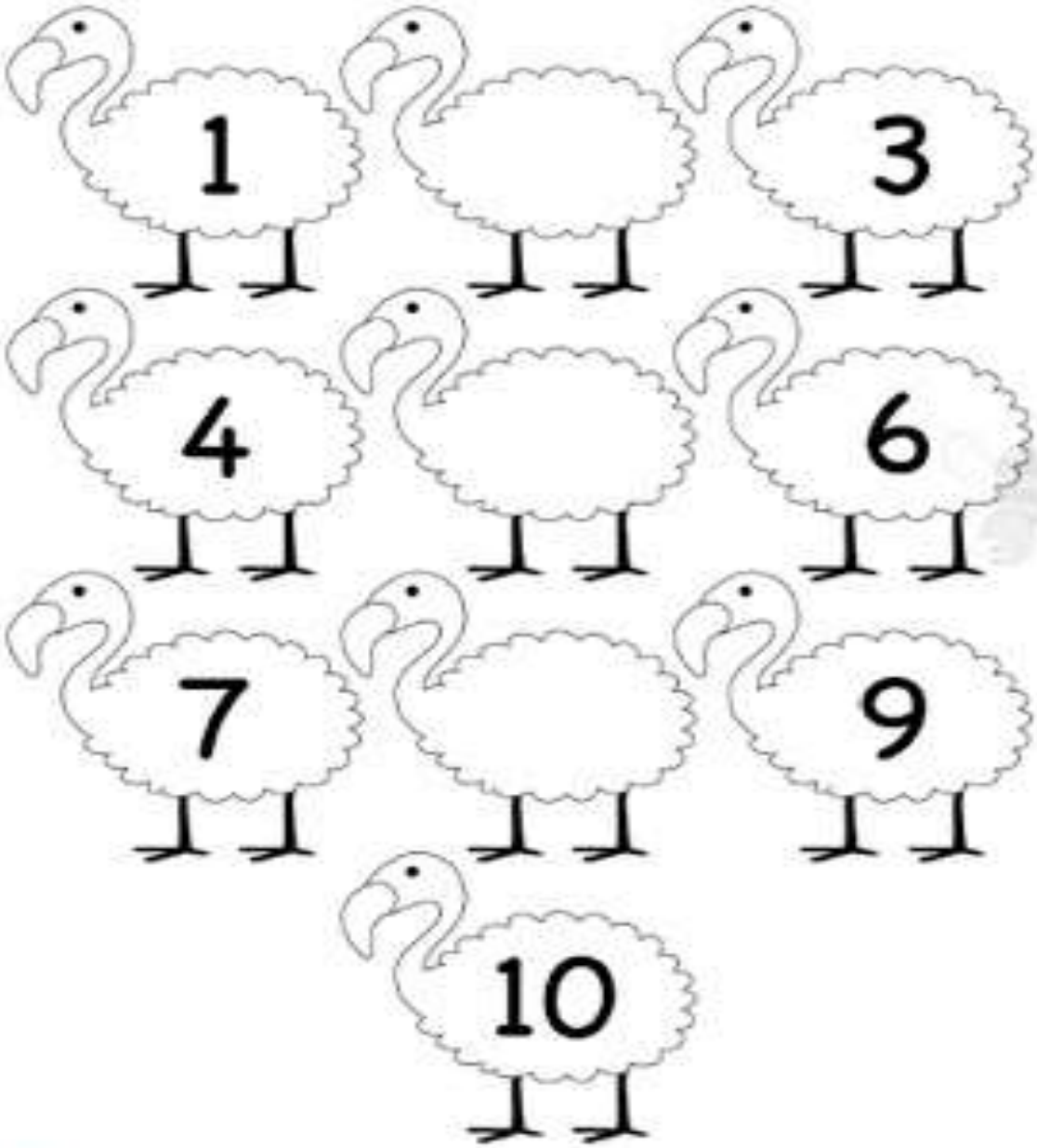

www.worksheetbee.com
Copyright © 2018. All rights reserved.

Name Date

ADDITION TO 10 SHEET 2

1 2 3 4 5 6 7 8 9 10

1) 6 + 1 =

2) 3 + 1 =

3) 5 + 2 =

4) 8 + 2 =

5) 4 + 1 =

6) 7 + 2 =

7) 9 + 1 =

8) 5 + 3 =

9) 3 + 2 =

10) 3 + 3 =

11) 2 + 3 =

12) 6 + 2 =

13) 4 + 4 =

14) 6 + 3 =

15) 3 + 6 =

16) 7 + 3 =

17) 5 + 5 =

18) 2 + 6 =

What do you notice about the answer to 6 + 3 and 3 + 6?

Free Math Sheets, Math Games and Math Help
MATH-SALAMANDERS.COM

Capacity

You can engage in the Powerpoint on Capacity on the school website.

Well done for all your great work.

VOLUME

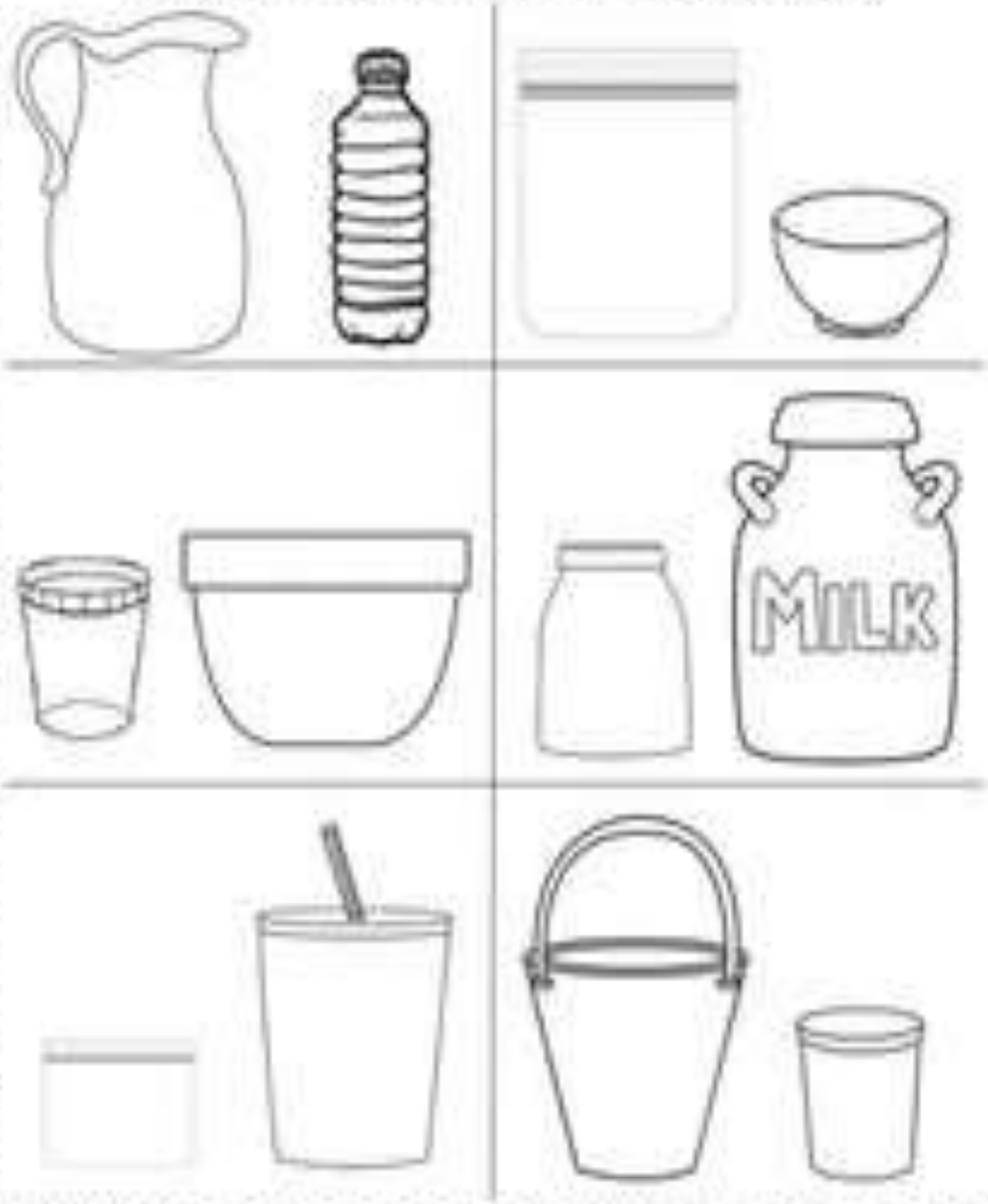

CIRCLE THE ONE WITH LESS VOLUME.

Capacity: Which Holds More? Name _____

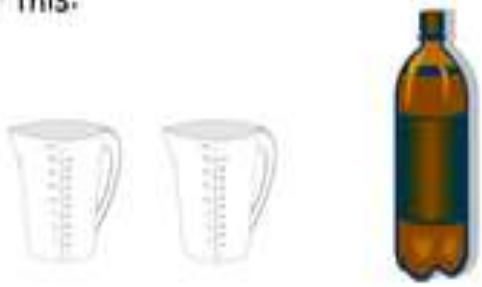

Remember this:

2 jugs = 1 bottle

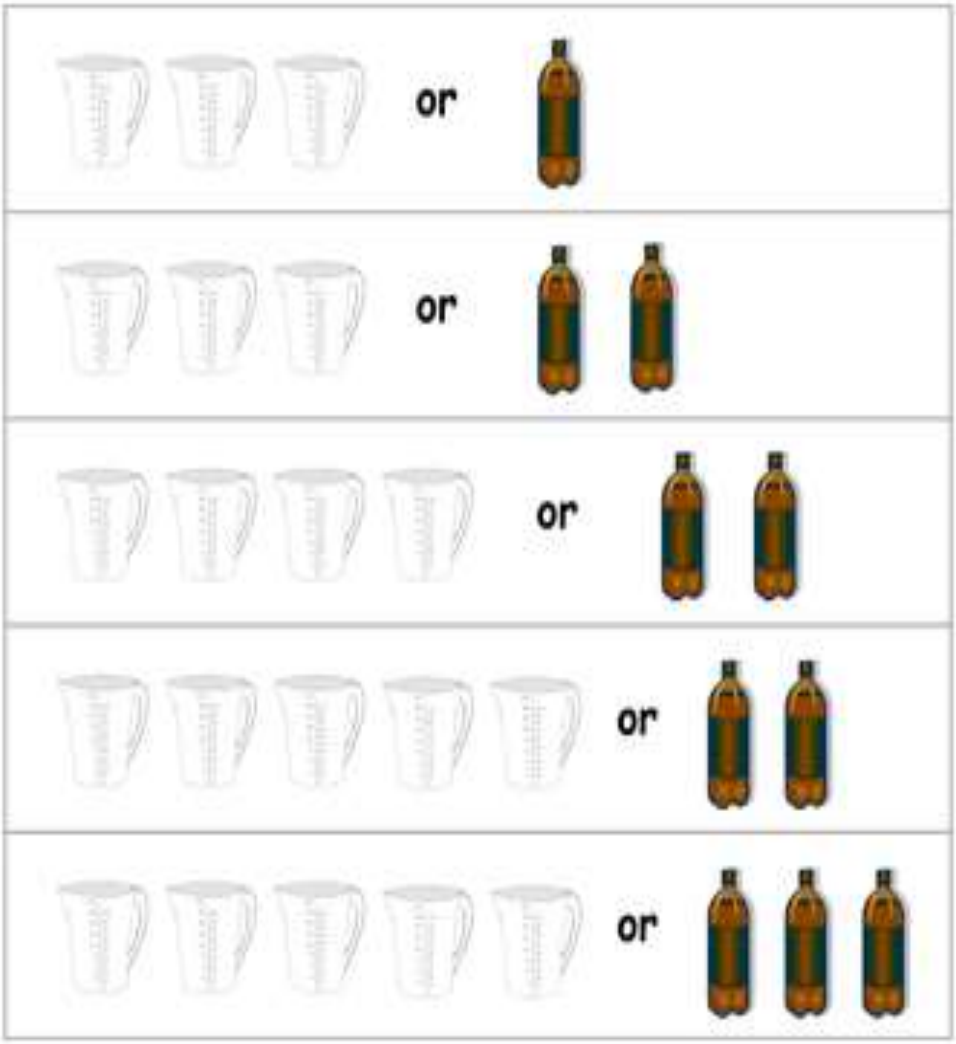

Circle the set that holds **more**:

Measurement Mania: **LITERS**

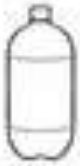

1 liter

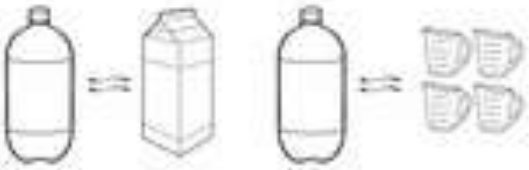

1 liter is about as much as 1 quart or 4 cups

Does it hold more or less than 1 **LITER**?

Circle the correct answer.

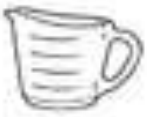

more less

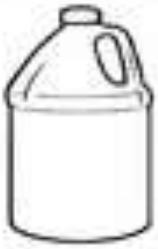

more less

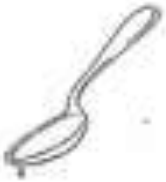

more less

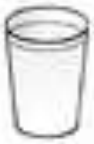

more less

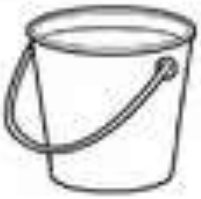

more less

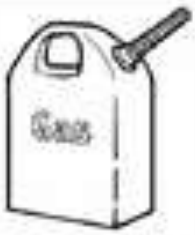

more less

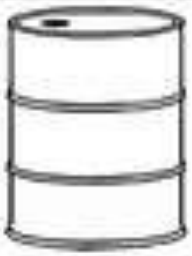

more less

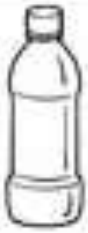

more less

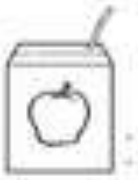

more less

education.com Copyright © 2003-2011 by Education.com

Below are some useful interactive websites to engage with Number and other Mathematical concepts.

https://www.splashlearn.com/

https://www.topmarks.co.uk/maths-games/5-7-years/counting

https://www.primarygames.com/math.php